True or False?

Both of these addition questions require an exchange.

H	T	O
100 100	10 10 10 10	1 1 1
100	10 10 10 10 10 10	1

	3	7	6
+		8	4

White Rose Maths

True

An exchange is required in both questions.

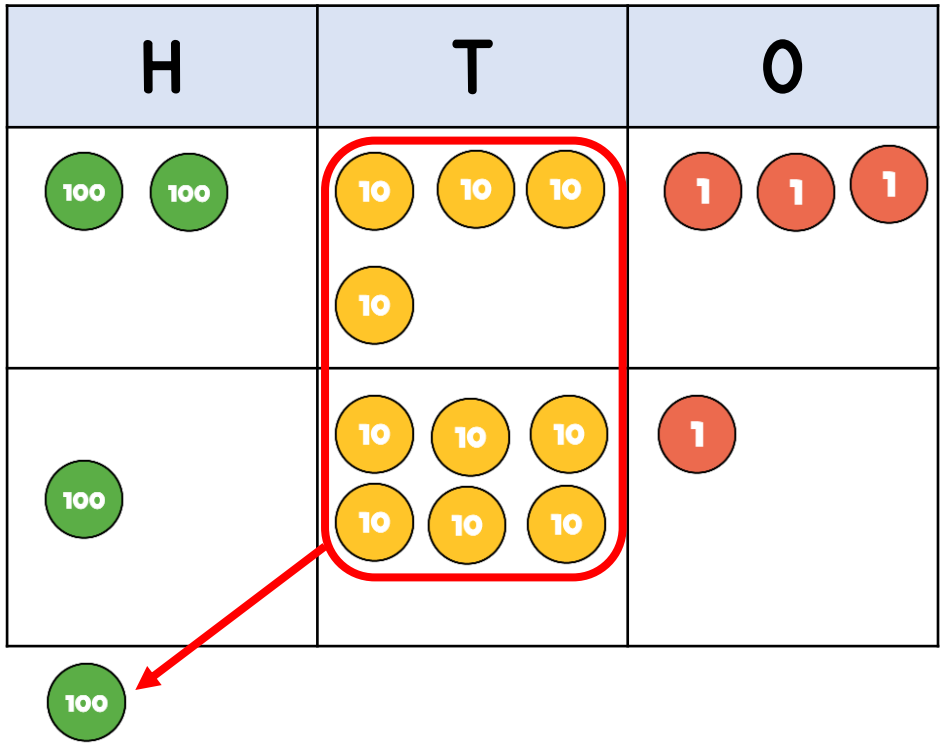

	3	7	6
+		8	4
	4	6	0
	1	1	