Lesson 1 - Four

Small step:	Resources needed:	Vocabulary:
Comparing Numbers to 5	Differentiated Worksheets Teaching Slides	How many? numeral, more, less, greater, fewer, most, least

Children look at different pictorial representations of numbers up to 5. They count how many objects there are and then identify which group has more and which group has fewer.

Key questions:
How many objects are there? Which picture shows the most? Which picture shows the least? Who has more?

★ Working Towards	★★ Working Within	★★★ Greater Depth
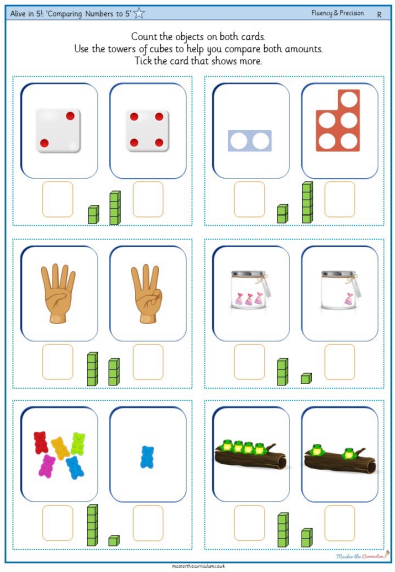	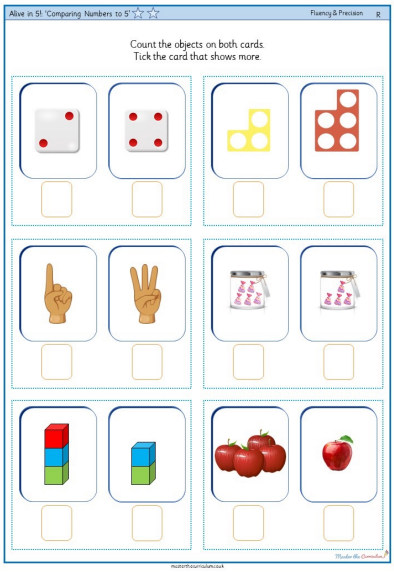	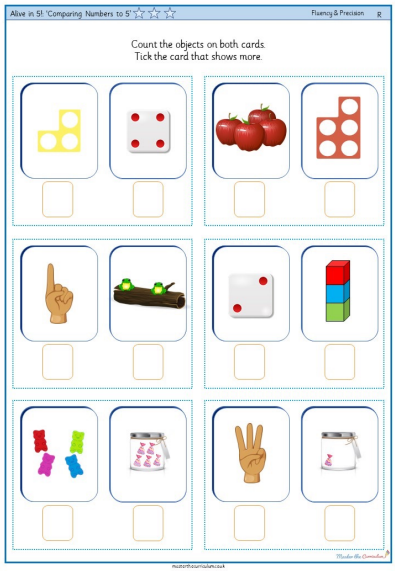
Children compare the objects on each pair of cards. There are two towers of cubes to represent how many are on each card so that the children can see which amount is greater. They tick the card with that shows more.	Children compare the objects on each pair of cards and tick the card with that shows more.	Children compare different representations of numbers up to 5. They tick the card that shows more.

Reasoning & Problem Solving

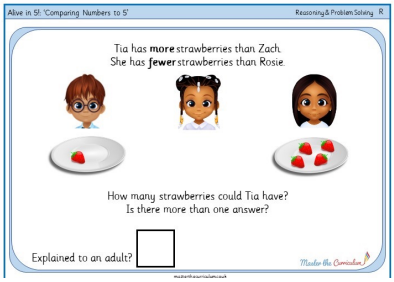

Count the objects on both cards.
Use the towers of cubes to help you compare both amounts.
Tick the card that shows more.

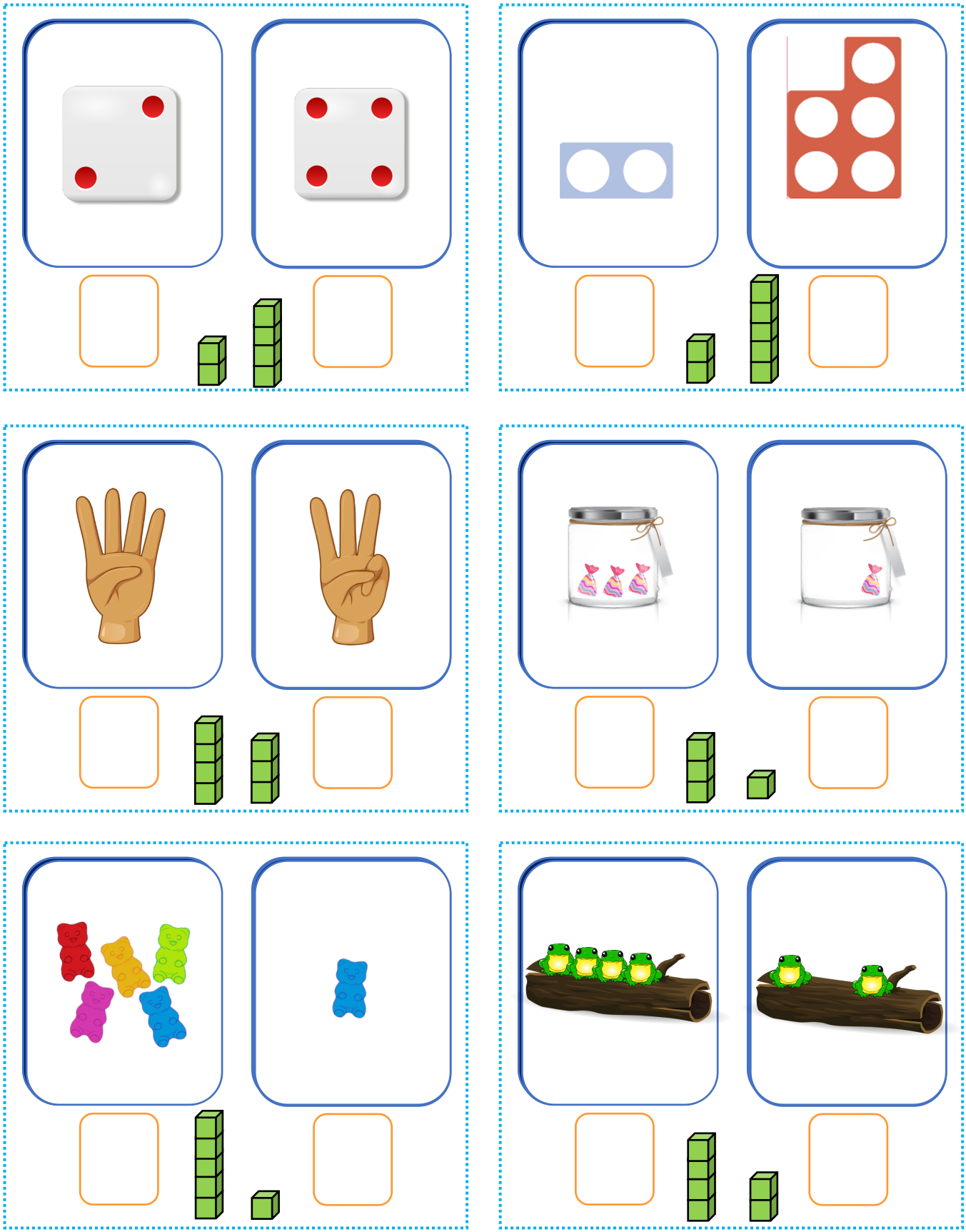

Count the objects on both cards.
Use the towers of cubes to help you compare both amounts.
Tick the card that shows more.

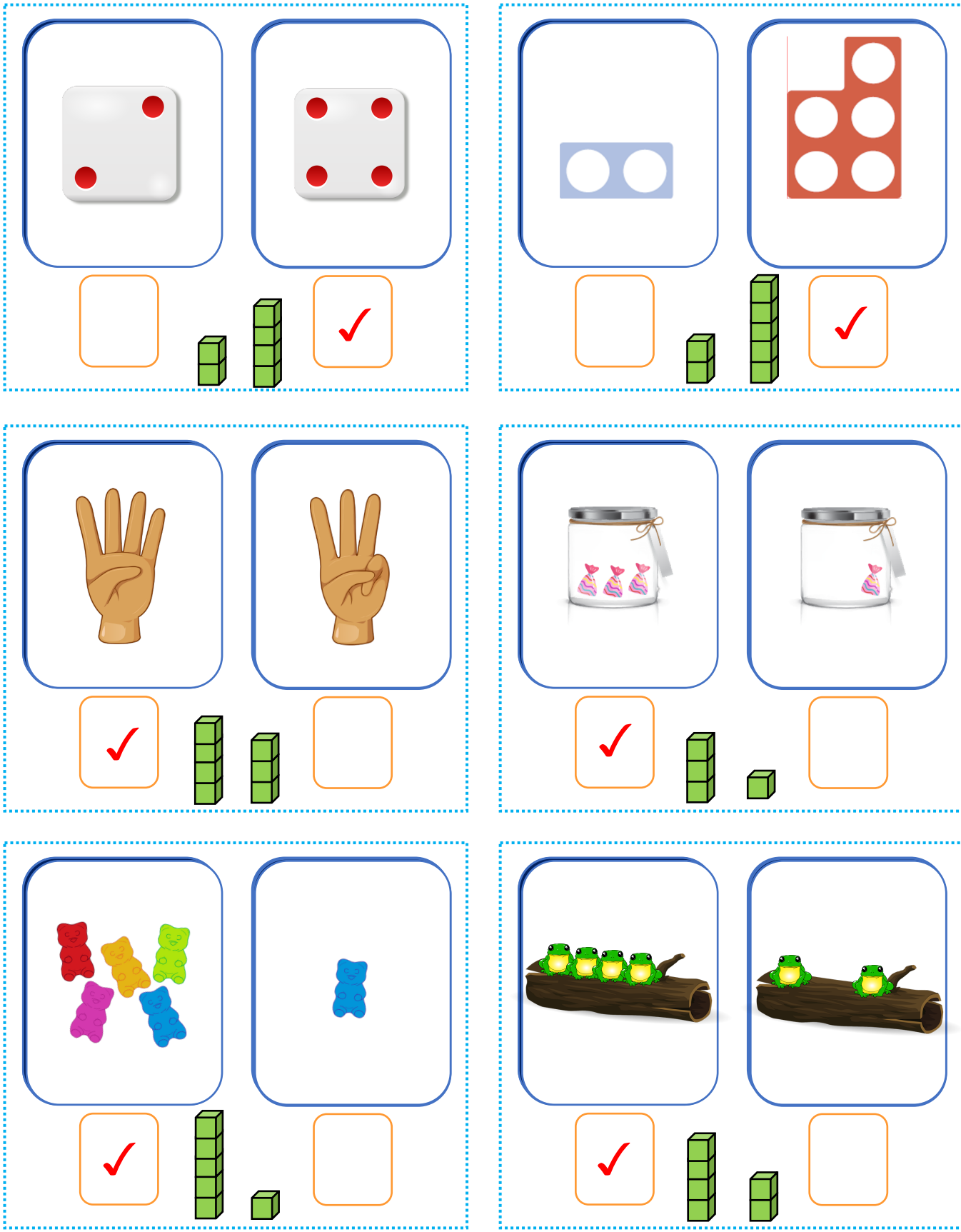

Count the objects on both cards.
Tick the card that shows more.

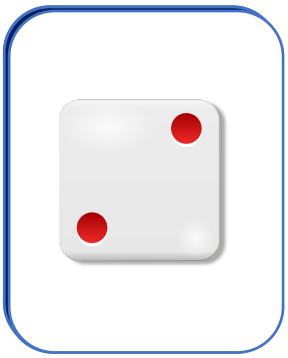
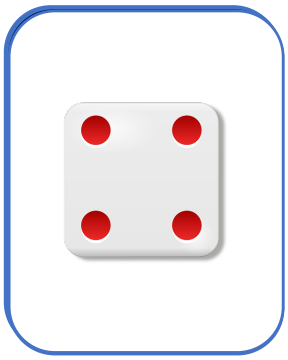
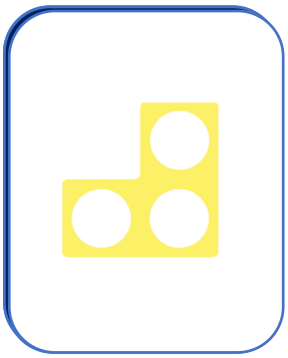
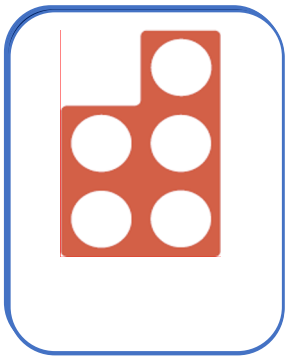
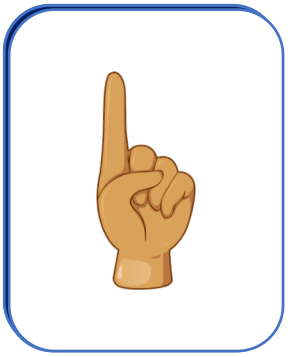
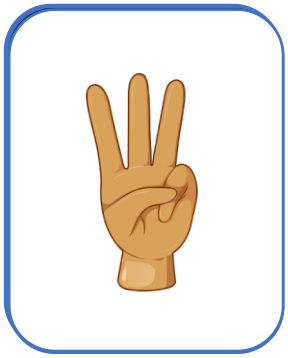
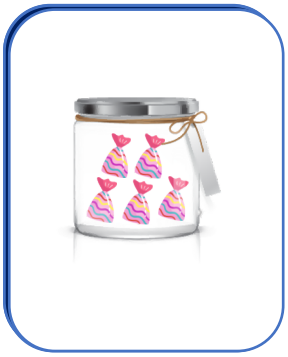
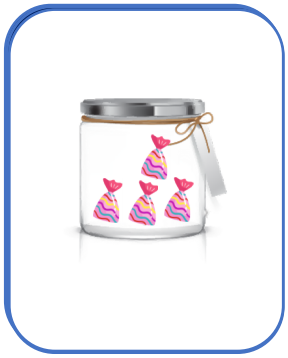
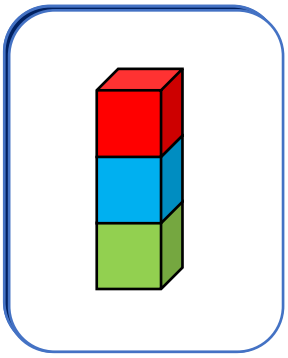
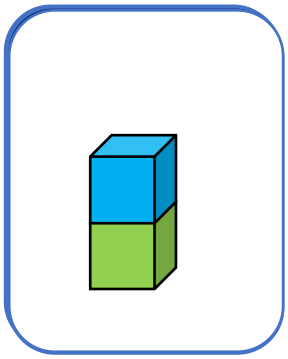
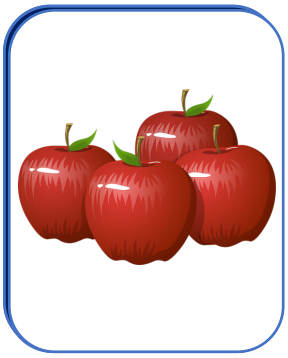
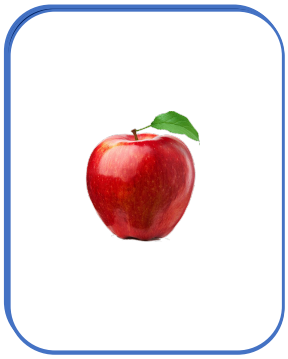

Count the objects on both cards.
Tick the card that shows more.

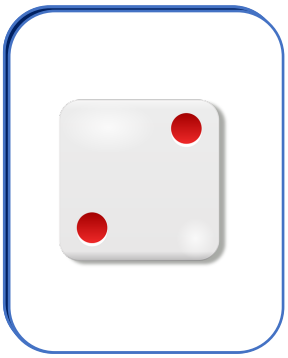
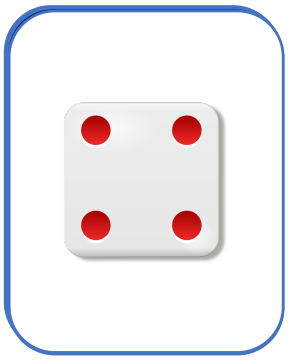

✓

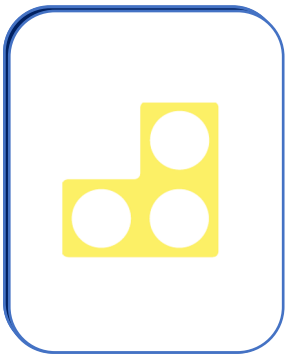
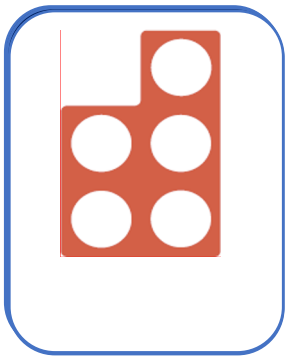

✓

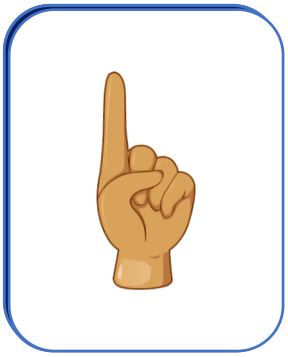
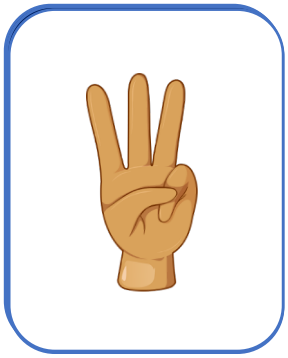

✓

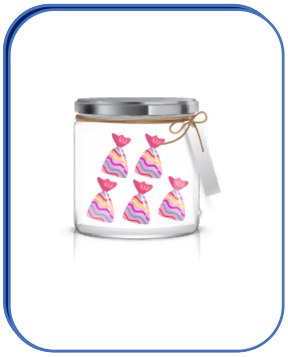
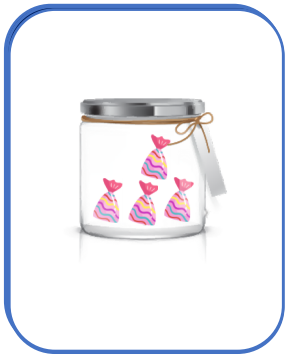

✓

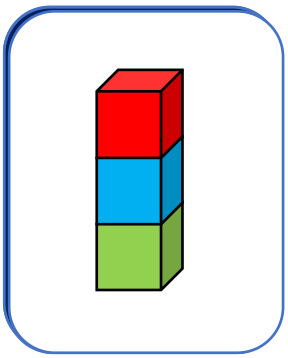
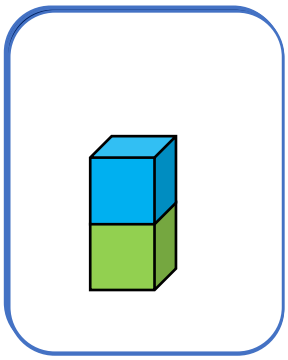

✓

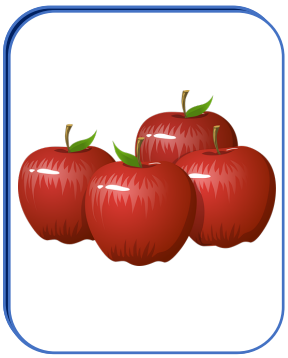
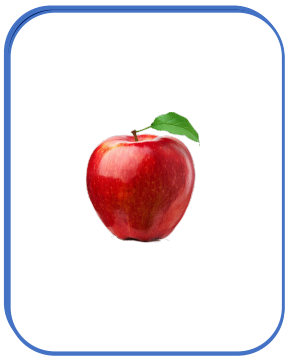

✓

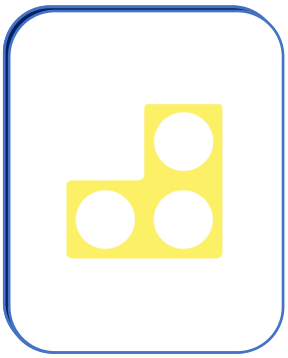

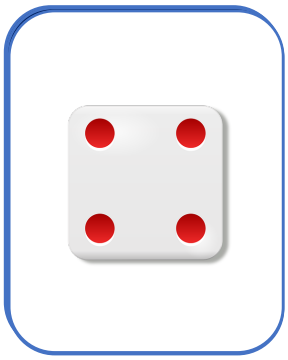

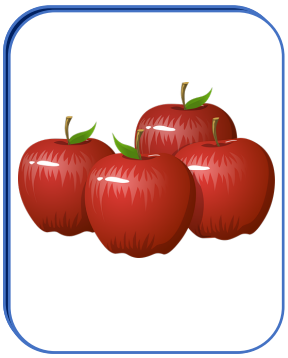

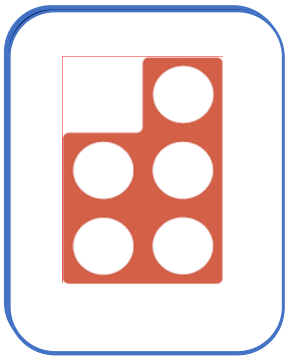

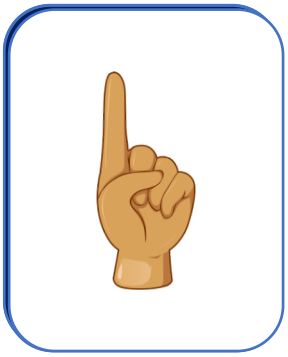

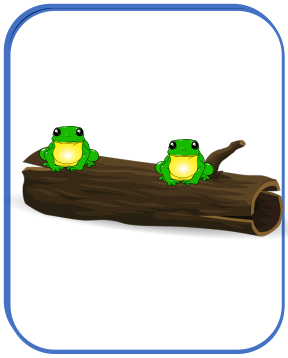

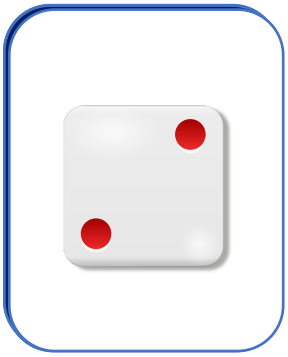

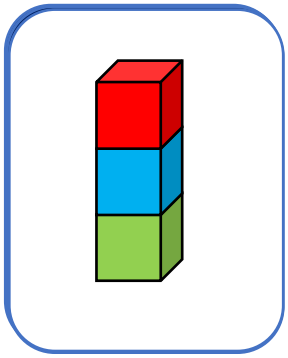

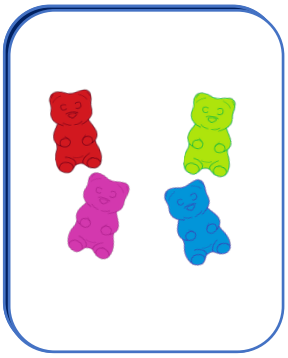

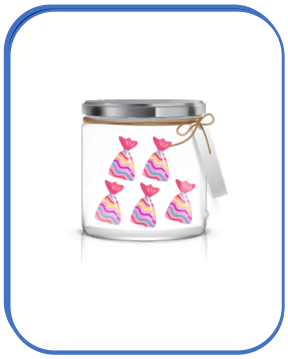

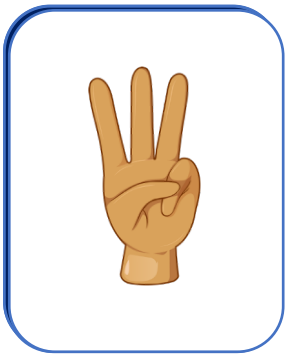

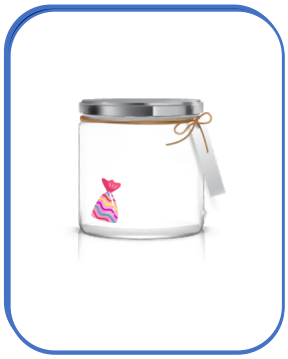

Count the objects on both cards.
Tick the card that shows more.

Count the objects on both cards.
Tick the card that shows more.

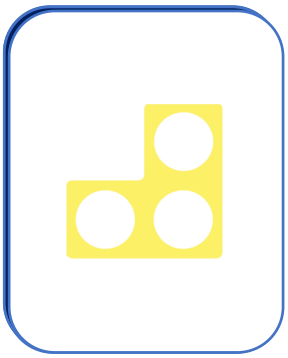
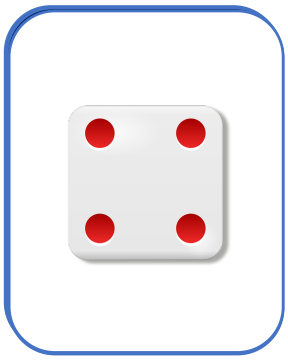

✓

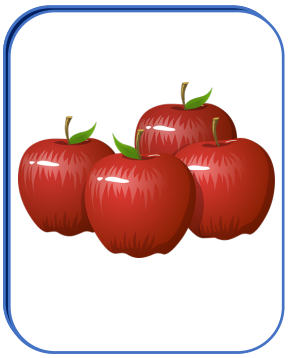
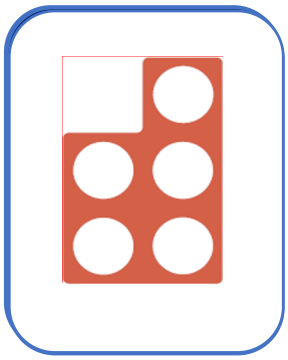

✓

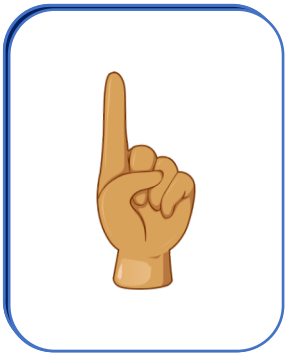
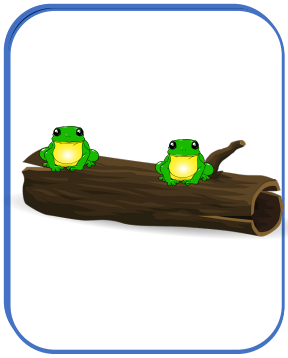

✓

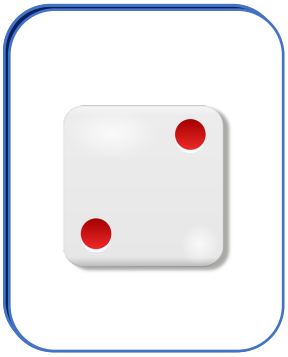
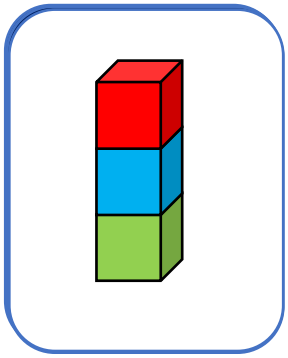

✓

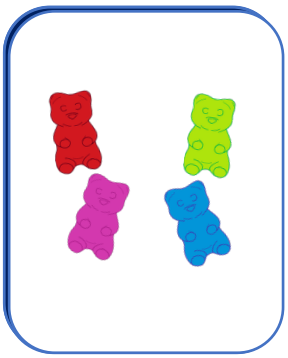
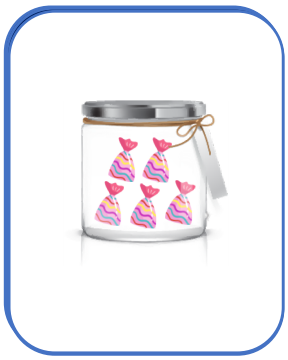

✓

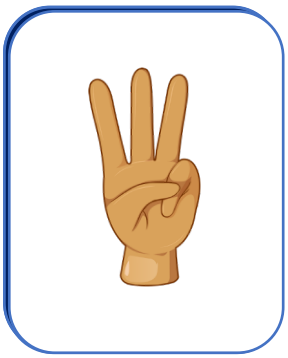
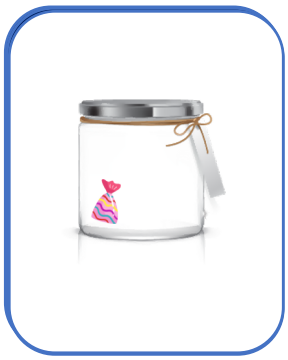

✓

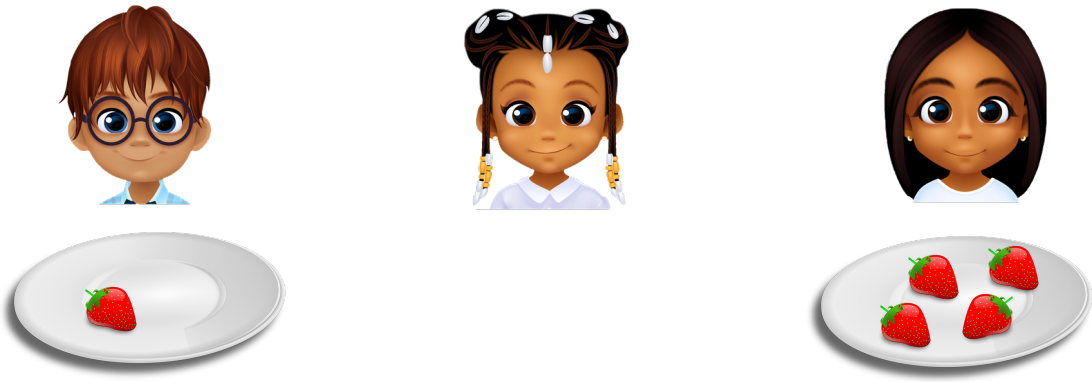

Tia has **more** strawberries than Zach.
She has **fewer** strawberries than Rosie.

How many strawberries could Tia have?
Is there more than one answer?

Explained to an adult?

Alive in 5!: 'Comparing Numbers to 5' Reasoning & Problem Solving R

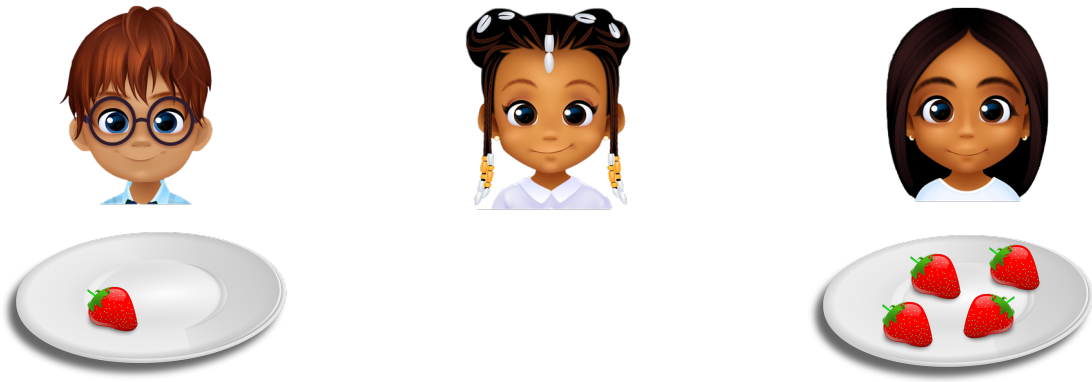

Tia has **more** strawberries than Zach.
She has **fewer** strawberries than Rosie.

How many strawberries could Tia have?
Is there more than one answer?

Explained to an adult?

Master the Curriculum
masterthecurriculum.co.uk

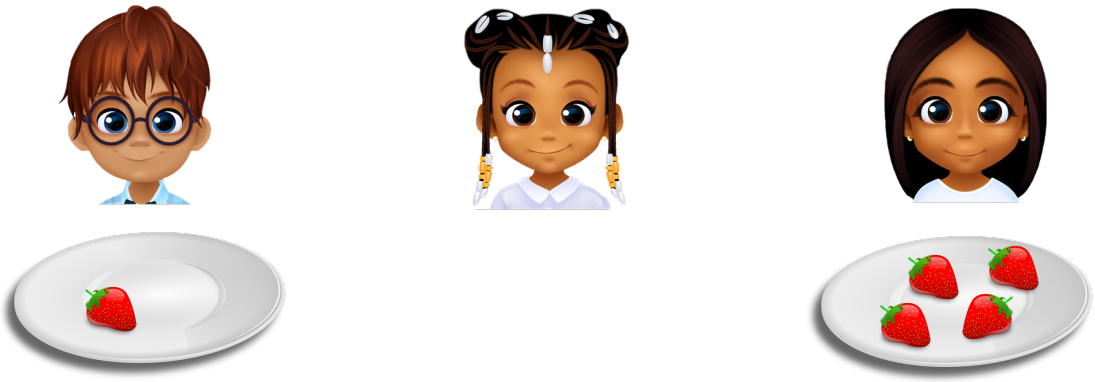

Tia has **more** strawberries than Zach.
She has **fewer** strawberries than Rosie.

How many strawberries could Tia have?
Is there more than one answer?

Children should explain that Tia could have 2 or 3 strawberries because 2 and 3 are both more than 1 and fewer than 4.

Alive in 5!: 'Comparing Numbers to 5' Reasoning & Problem Solving R

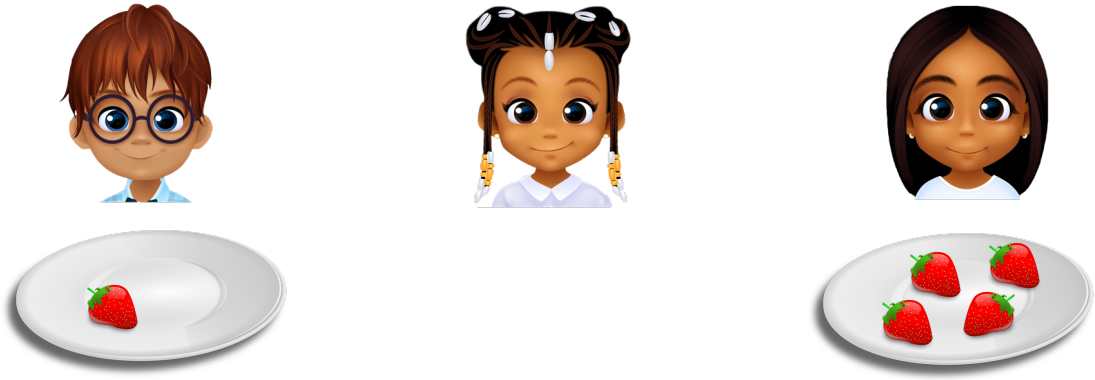

Tia has **more** strawberries than Zach.
She has **fewer** strawberries than Rosie.

How many strawberries could Tia have?
Is there more than one answer?

Children should explain that Tia could have 2 or 3 strawberries because 2 and 3 are both more than 1 and fewer than 4.

Master the Curriculum
masterthecurriculum.co.uk